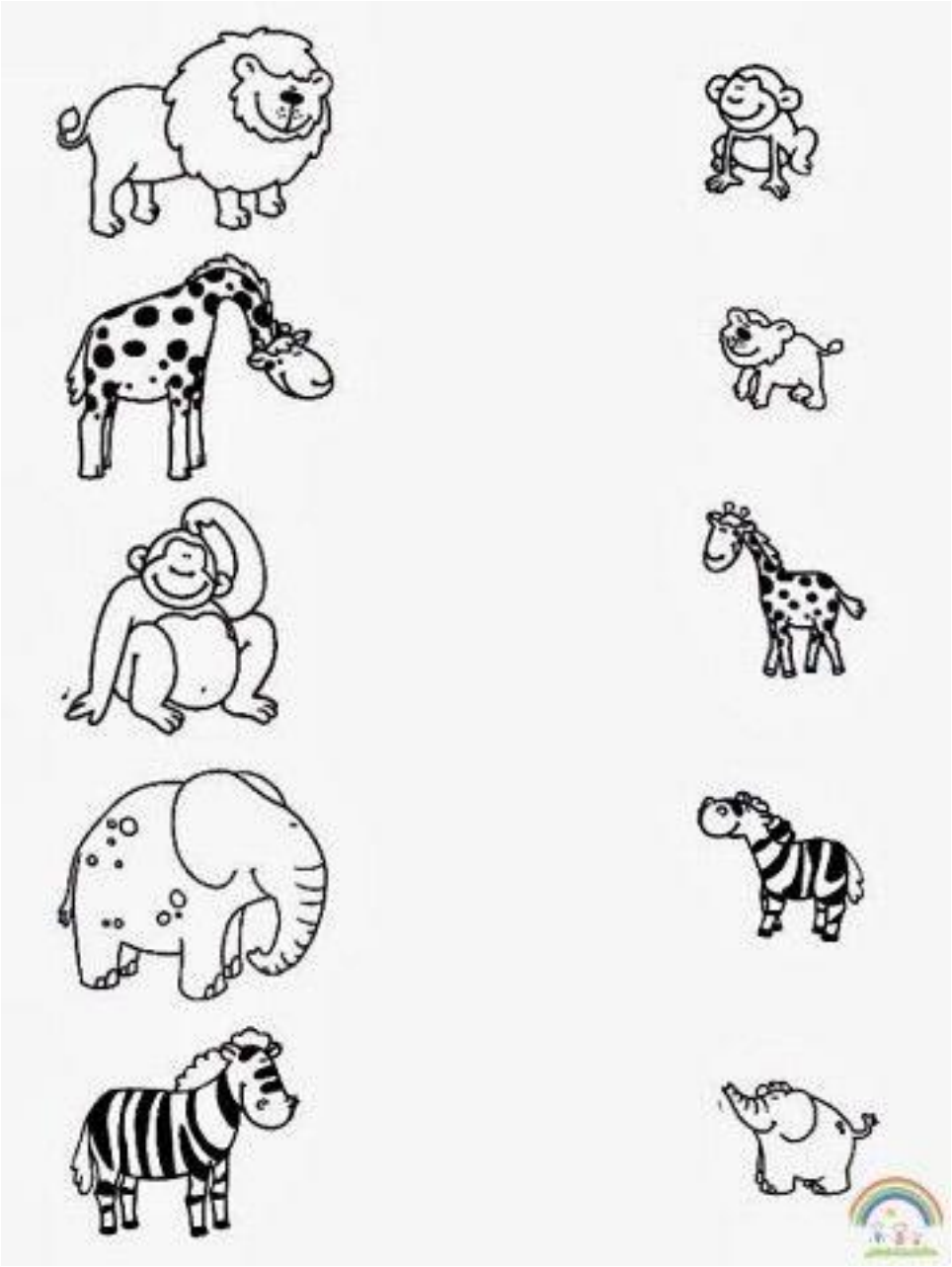

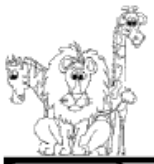

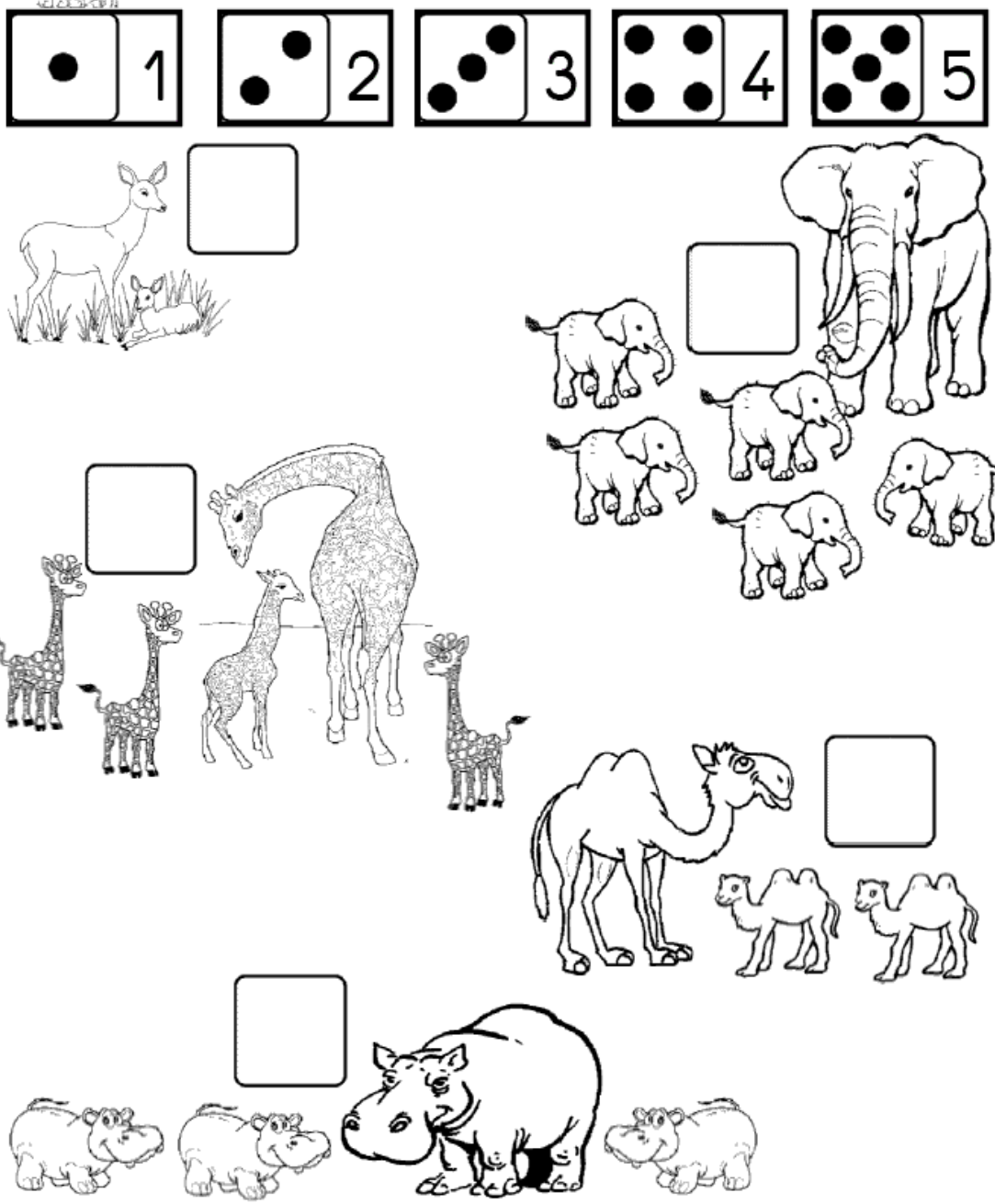

Compte le nombre de petits de chaque maman animal.
Inscris ce nombre dans la case.

*

JT

W.I.: Hoeveelheden representeren in cijfers tot 6.

	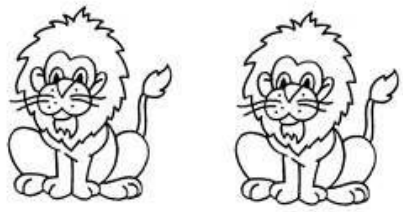
	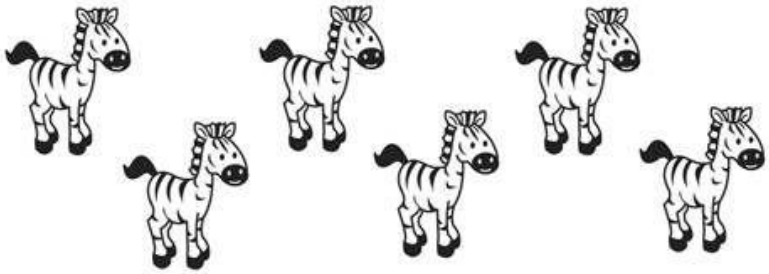
	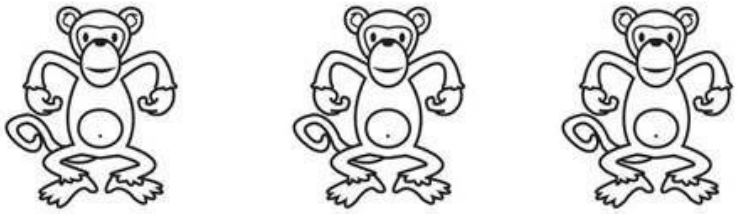
	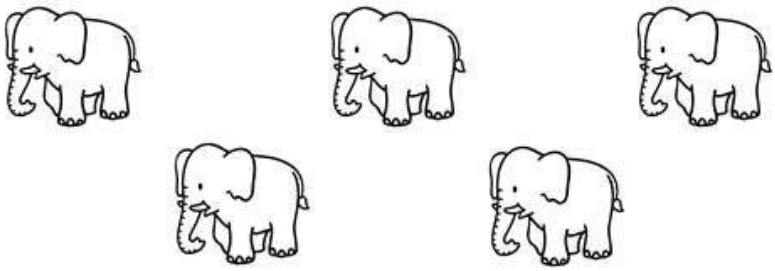
	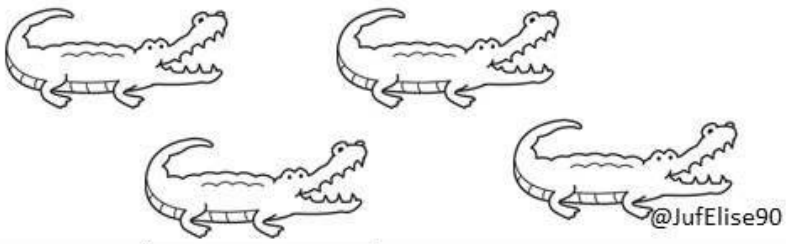